
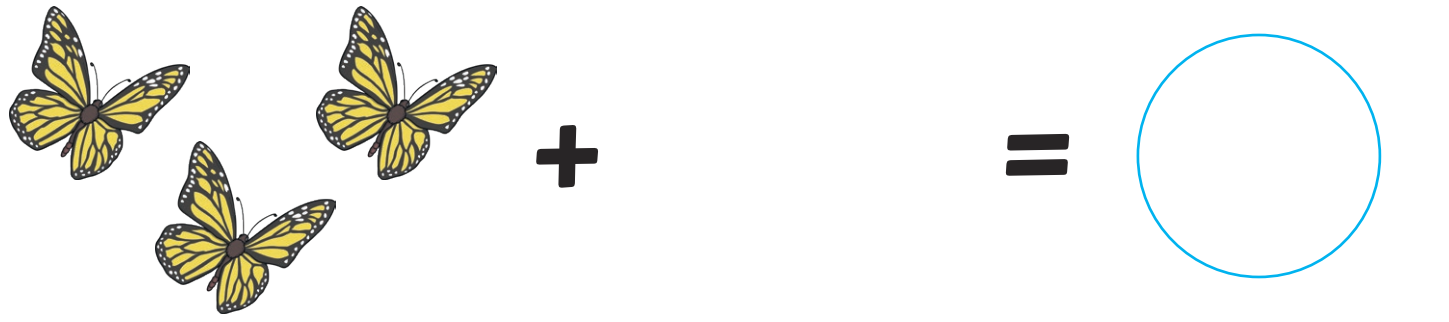


# Minibeast Addition


Write the answers in the circles.




1 ladybug + 4 ladybugs = 5 ladybugs



3 butterflies + 0 butterflies = 3 butterflies



0 beetles + 2 beetles = 2 beetles


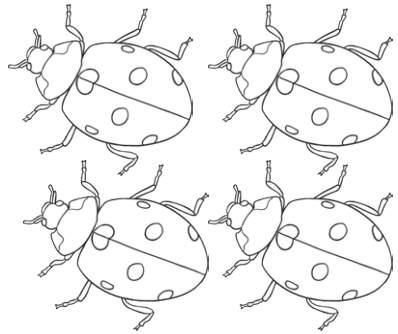



2 snails + 3 snails = 5 snails




0 bees + 1 bee = 1 bee



# Answers

 $+$  $=$ 


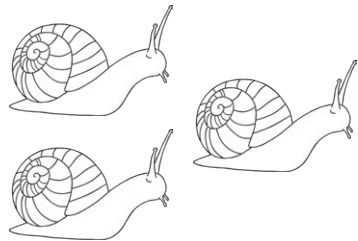

1 + 4 = 5

 $+$  $=$ 



3 + 0 = 3

$+$  $=$ 

0 + 2 = 2

 $+$  $=$ 

2 + 3 = 5

$+$  $=$ 

0 + 1 = 1